hoeveel nog in de doos?

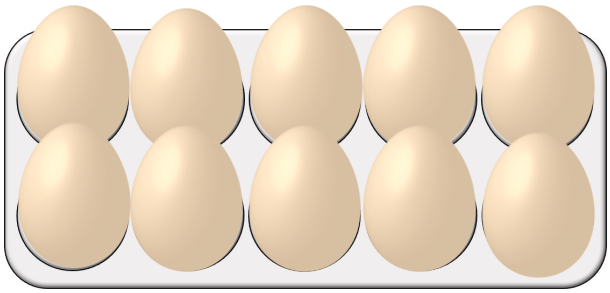

in de doos passen 10 eieren

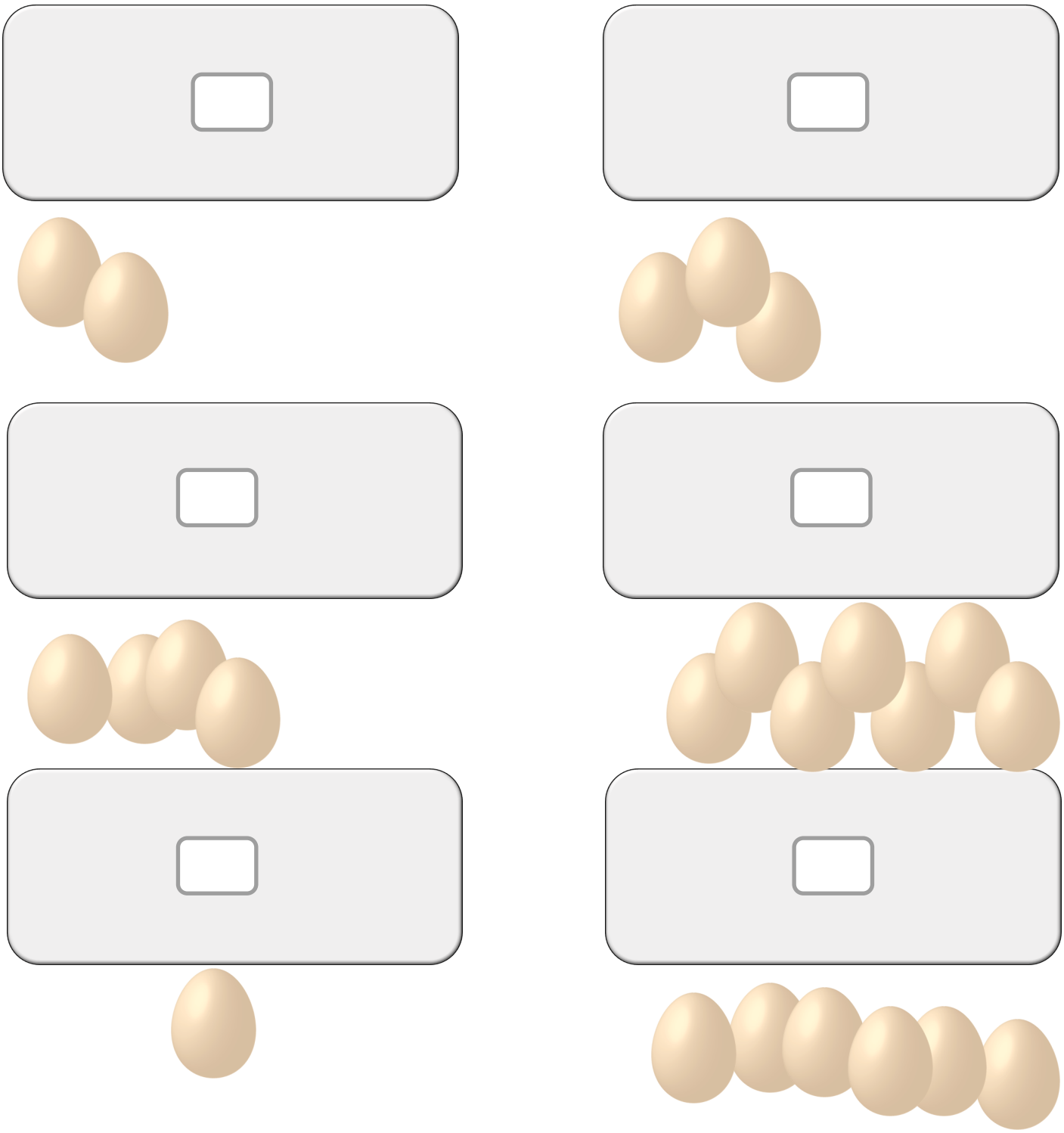

1 2 3 4 5 6 7 8 9 10

inmnsas

hoeveel nog in de doos?

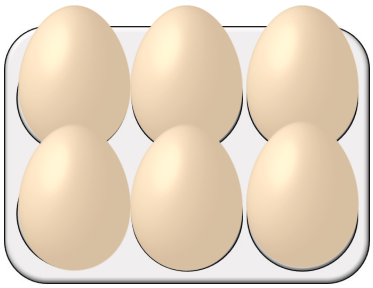

in de doos passen 6 eieren

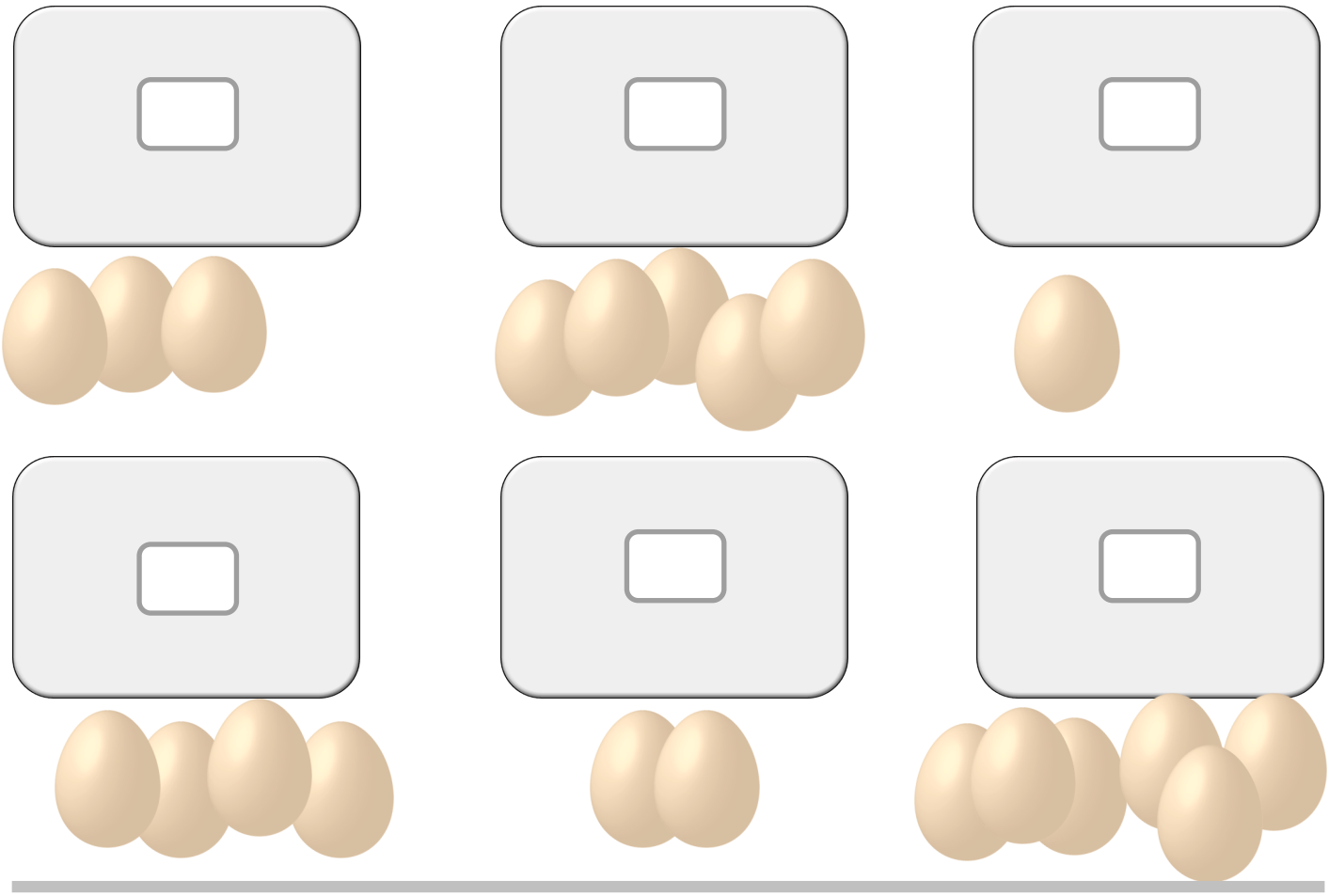

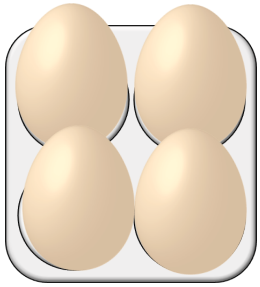

in de doos passen 4 eieren

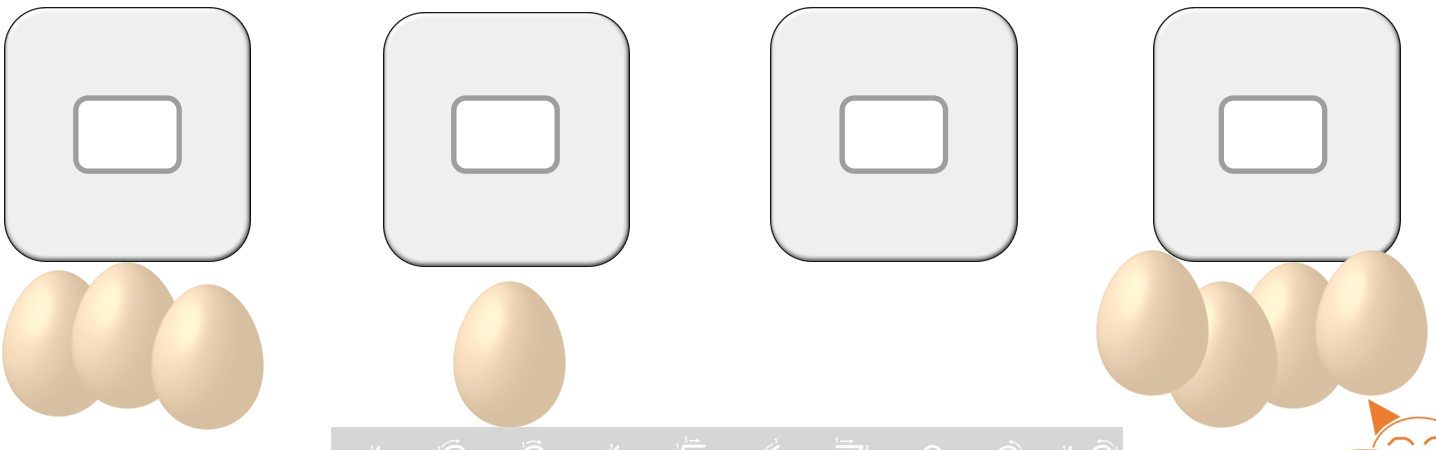

1 2 3 4 5 6 7 8 9 10

inmnsas